CÁC SỐ 17, 18, 19, 20

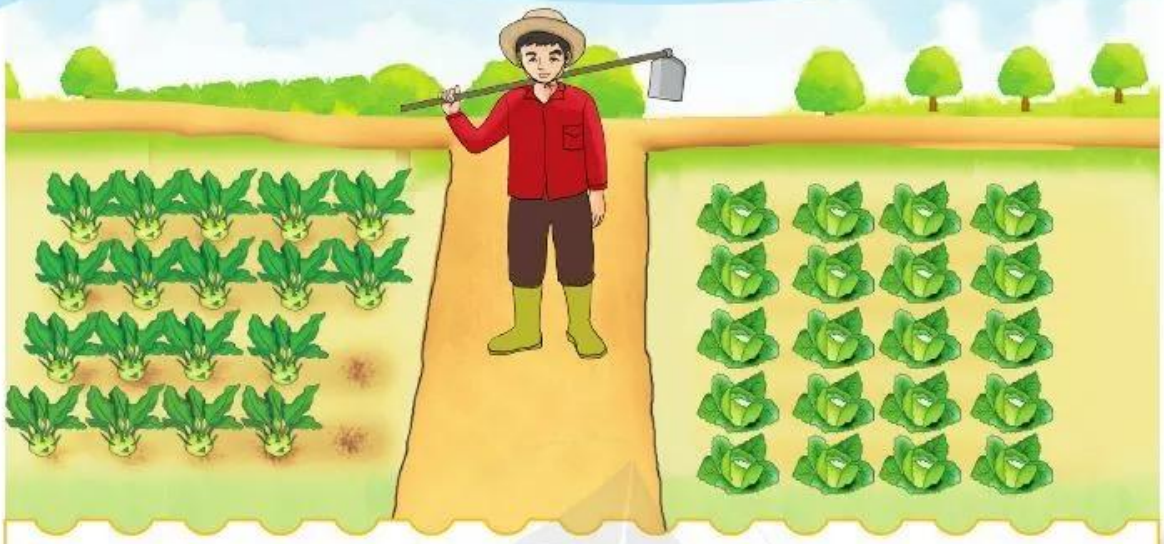

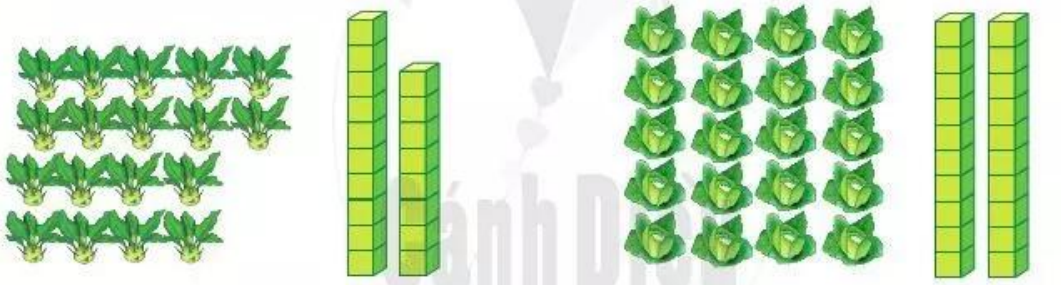

mười tám
18

hai mươi
20

1 Số ?

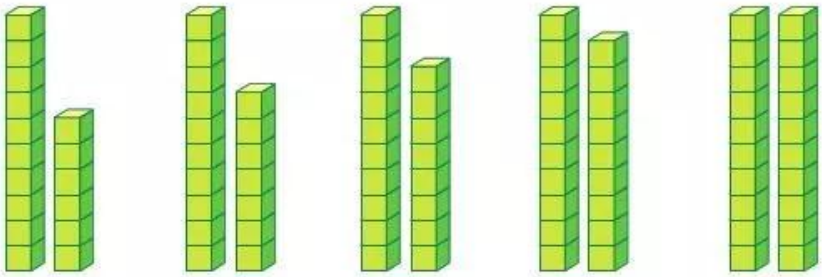

16 ? ? ? ?

2 Số ?

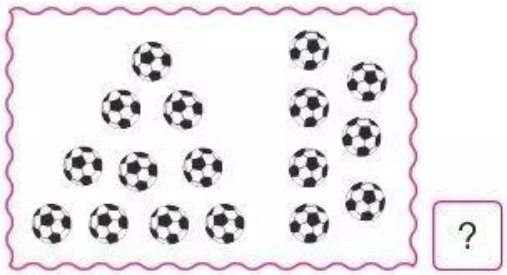

?

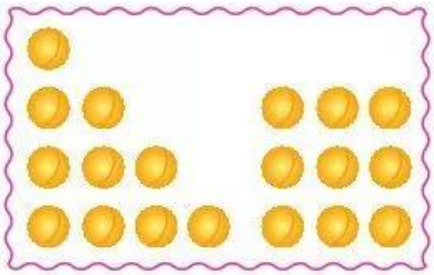

?

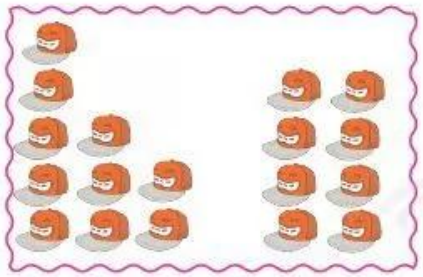

?

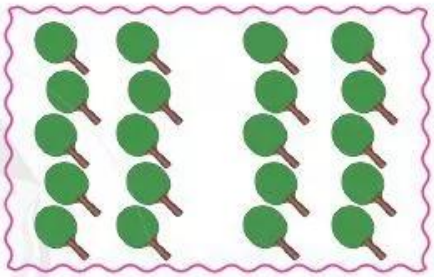

?

3 Số ?

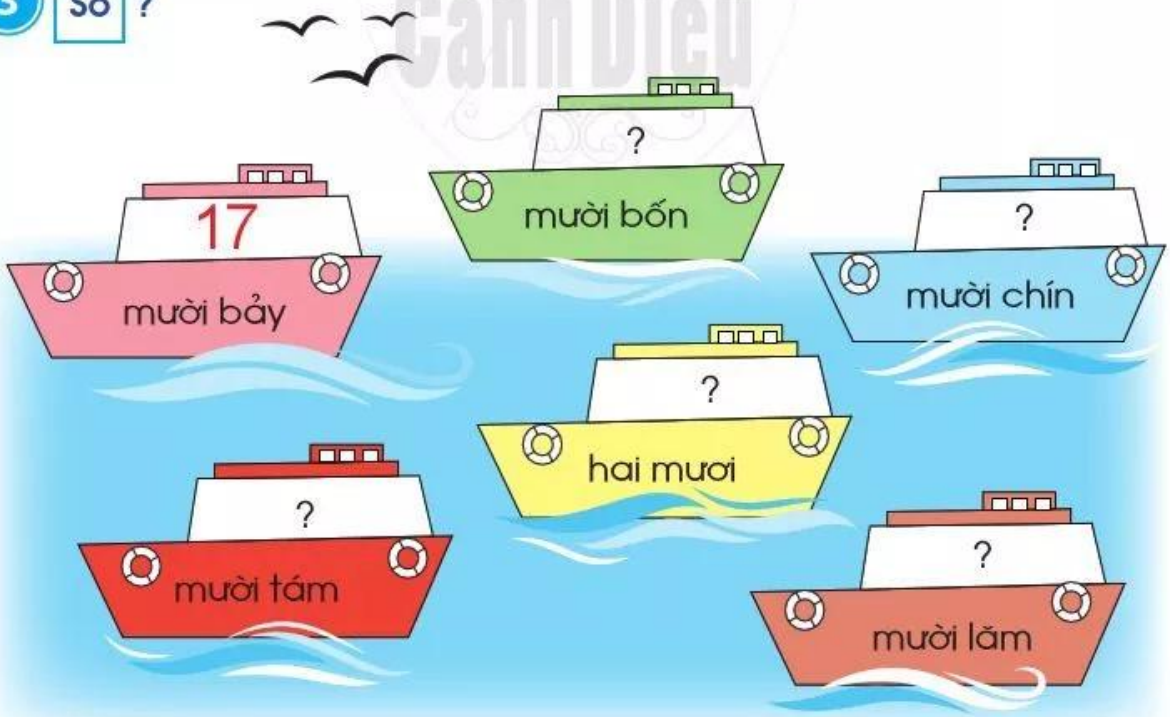

4 Số ?

11 ? ? 14 ? ? 17 ? ? 20

20 19 18 ? ? ? ? ? ? ?

5

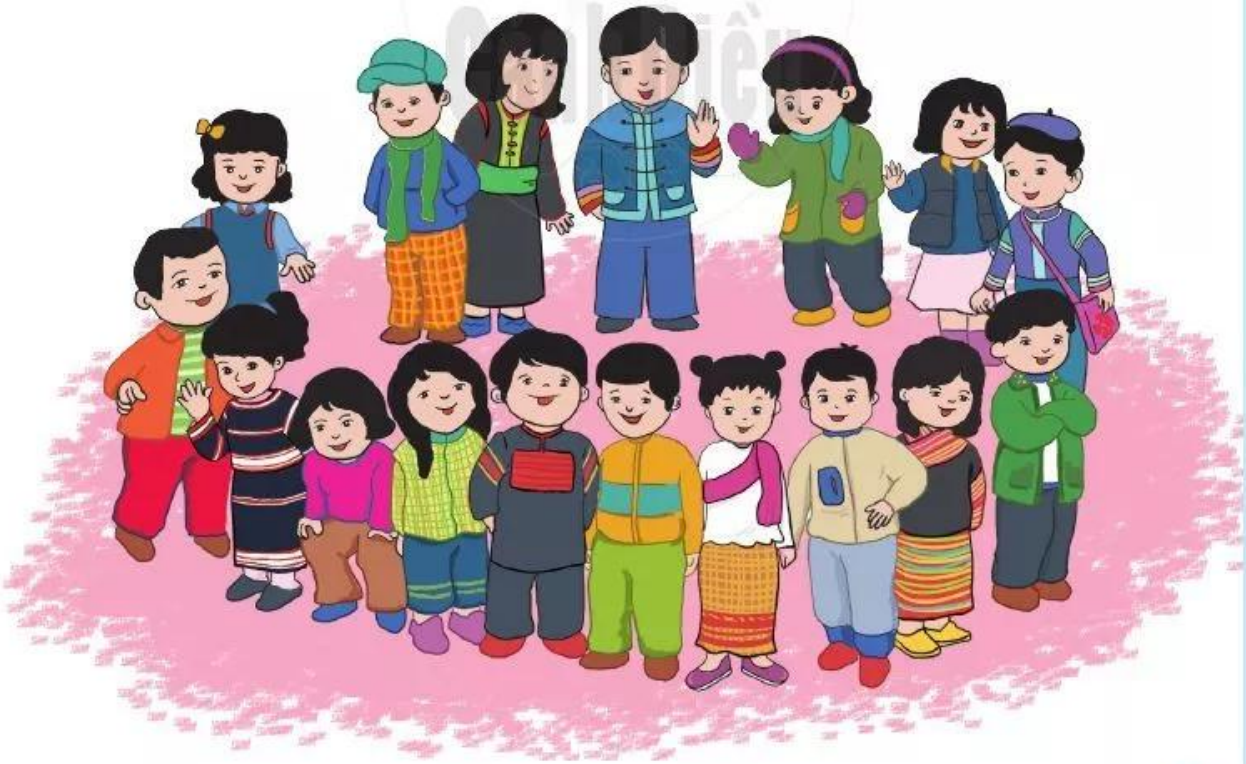

Xem tranh rồi trả lời câu hỏi:

a) Có tất cả bao nhiêu bạn?

b) Có bao nhiêu bạn nam?