PHÉP CỘNG

1

+	+	+							

2 Viết phép cộng (theo mẫu).

Mẫu:

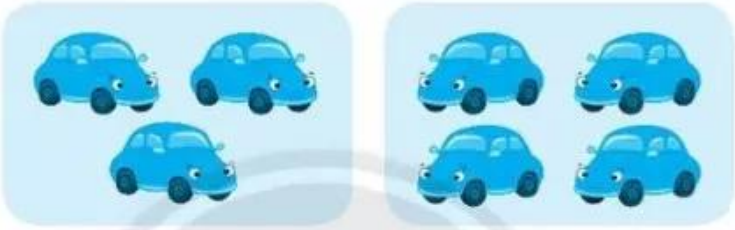

3 + 4 = 7

a)

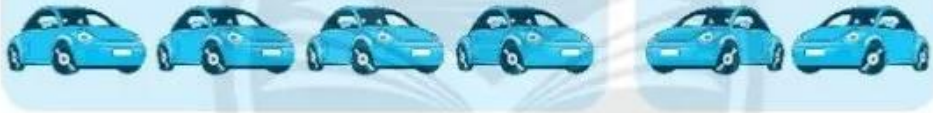

. . . . . .

b)

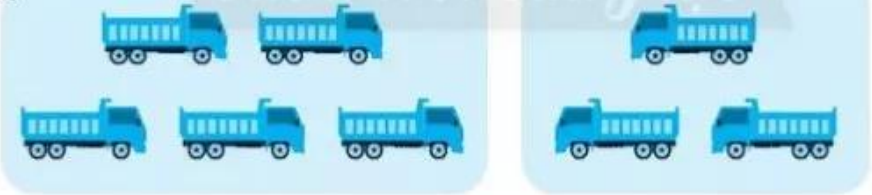

. . . . . .

c)

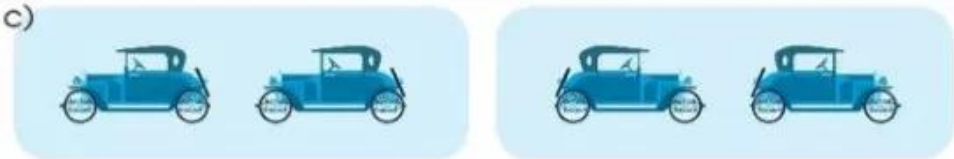

. . . . . .

3 Viết phép cộng (theo mẫu).

Mẫu:

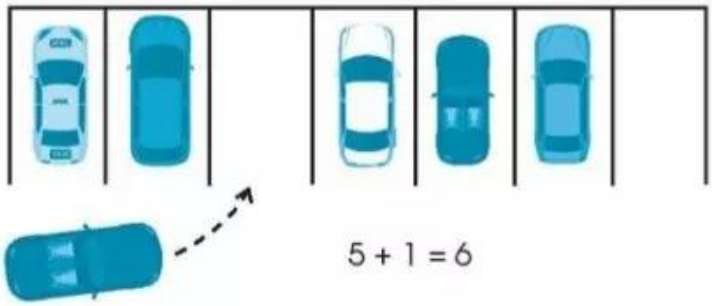

5 + 1 = 6

a)

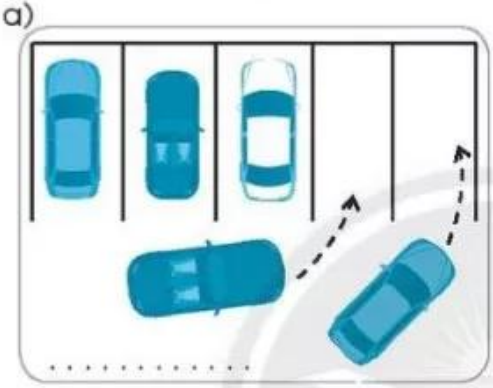

b)

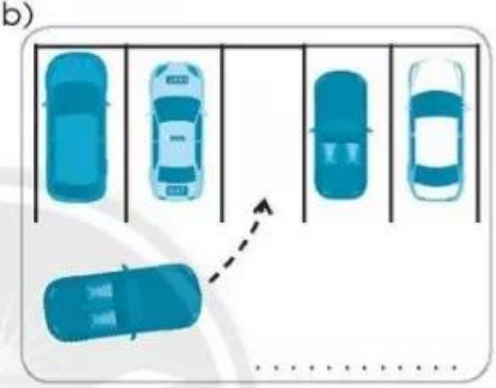

c)

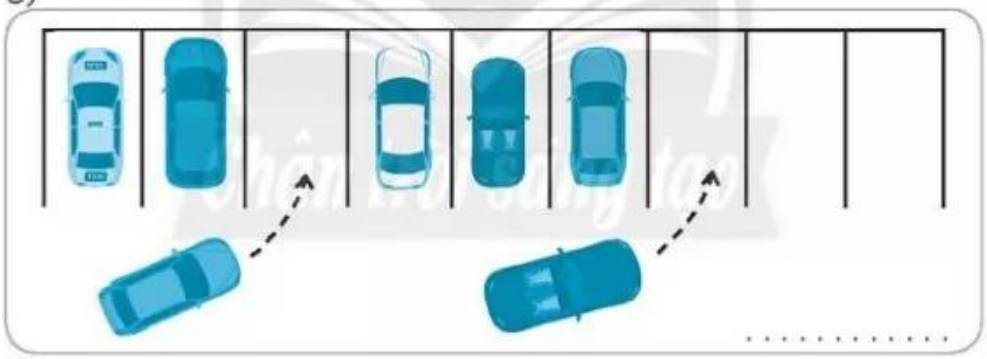

d)

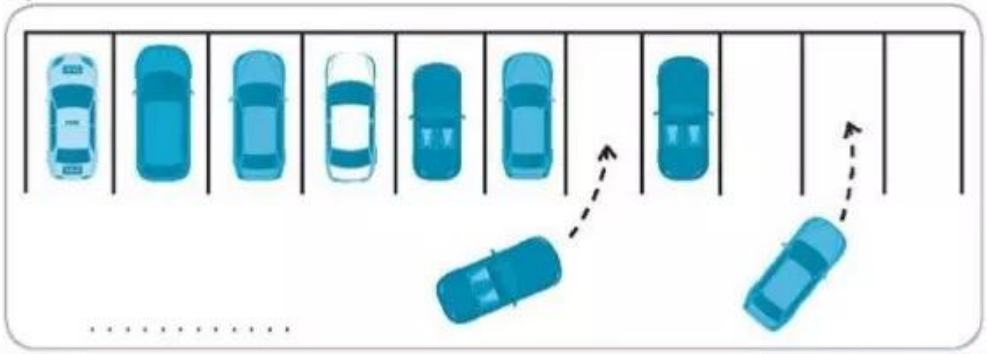

4 Làm theo mẫu.

Mẫu:

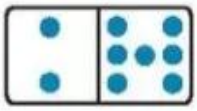

2 + 7 = 9

a)

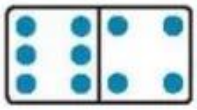

. . . . . .

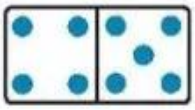

. . . . . .

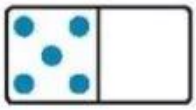

. . . . . .

b)

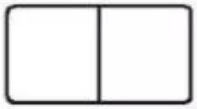

1 + 3 = . . .

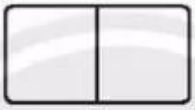

0 + 2 = . . .

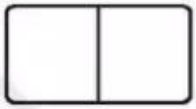

3 + 3 = . . .

5 Tô màu (theo mẫu).

Mẫu:

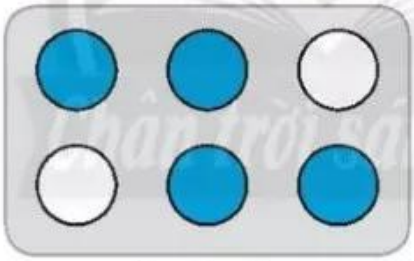

6 = 4 + 2

a)

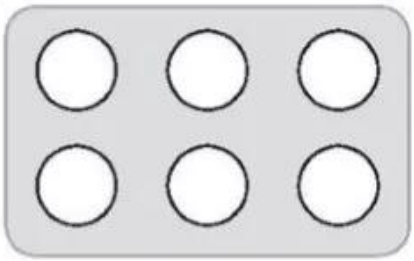

6 = 3 + 3

b)

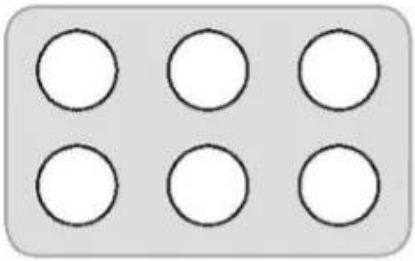

6 = 5 + 1

6 Viết phép tính (theo mẫu).

Mẫu:

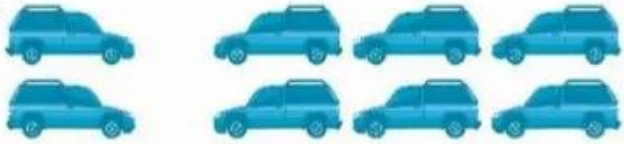

2 + 6 = 8

6 + 2 = 8

a)

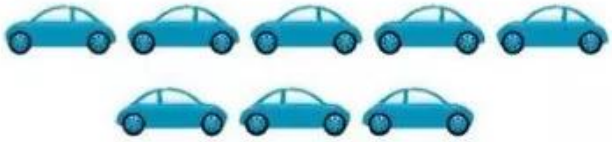

....

b)

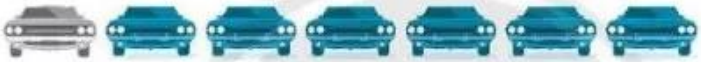

....

c)

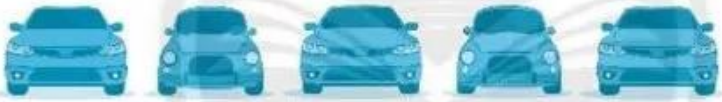

....

d)

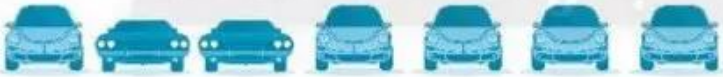

....

7 Số?

a) Có . . . . 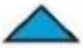

Có . . . . 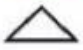

b)

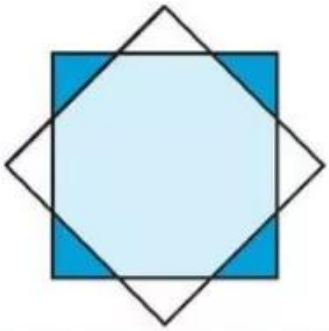

Có tất cả . . . . hình tam giác.